1

DepED
DEPARTMENT OF EDUCATION

Learning Activity Sheet for Mathematics

Quarter 3
Week
8

GOVERNMENT PROPERTY
NOT FOR SALE

Learning Activity Sheet for Mathematics Grade 1
Quarter 3: Week 8

This material is intended exclusively for the use of teachers in the implementation of the MATATAG K to 10 Curriculum. It aims to assist in delivering the curriculum content, standards, and lesson competencies.

The Intellectual Property Code of the Philippines states that "No copyright shall subsist in any work of the Government of the Philippines. However, prior approval of the government agency or office wherein the work is created shall be necessary for exploitation of such work for profit. Such agency or office may, among other things, impose as a condition the payment of royalties."

Borrowed materials (e.g., texts, illustrations, musical notations, photos, and other copyrightable, patentable contents) included in this learning resource are owned by their respective copyright and intellectual property right holders. Where applicable, DepEd has sought permission from these owners specifically for the development and printing of this learning resource. As such, using these materials in any form other than agreed framework requires another permission and/or licensing.

No part of this material, including its original and borrowed contents, may be reproduced in any form without written permission from the Department of Education.

Every care has been taken to ensure the accuracy of the information provided in this material. For inquiries or feedback, please call the Office of the Director of the Bureau of Learning Resources via telephone numbers (02) 8634-1072 and 8631-6922 or send an email to blr.od@deped.gov.ph.

The Department of Education would like to extend its sincere appreciation and gratitude to the United States Agency for International Development and RTI International through its ABC+ Project and UNICEF for supporting and providing technical assistance in the development of the MATATAG learning resources.

Published by the Department of Education
Secretary: Sonny M. Angara
Undersecretary: Gina O. Gonong

Development Team

Writer:	UP NISMED (Dana M. Ong and Aida I. Yap)
Content Reviewer:	Melanie C. Unida and Richie Noveloso
Language Evaluators:	Gemma B. Espadero and Ellen Dela Cruz
Illustrator:	Jason O. Villena
Layout Artist:	Lorraine Anne B. Ang

Management Team
Bureau of Curriculum Development
Bureau of Learning Delivery
Bureau of Learning Resources

Department of Education – Bureau of Learning Resources (DepEd- BLR)

Office Address:	Ground Floor, Bonifacio Building, DepEd Complex Meralco Avenue, Pasig City Philippines 1600
Telefax:	(02) 8634-1054; 8634-1072; 8631-4985
Email Address:	blr.lrqad@deped.gov.ph; blr.lrpd@deped.gov.ph

ASSESSMENT 1

Put a "✓" if the arrangement shows a repeating pattern and "**X**" if it does not.

1.

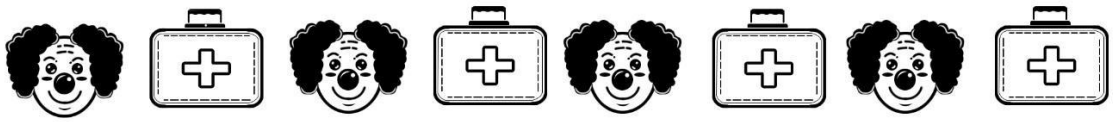

2.

1 9 2 9 3 9 4 9 5 9 6

3.

8 8 S 8 8 S 8 8 S 8 8 S

ASSESSMENT 2

Study the two sets of arrangements below.

Set A

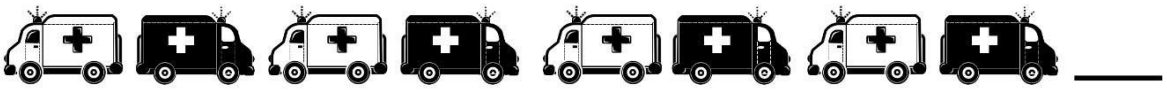

Set B

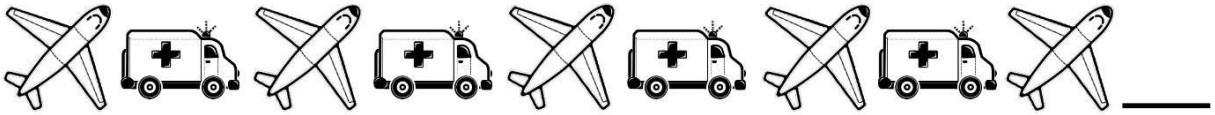

Answer the following questions.

1. Can this 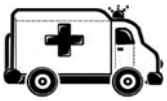 be placed on the blank in Set A to continue the repeating pattern? Why or why not?

2. Can this 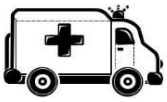 be placed on the blank in Set B to continue the repeating pattern? Why or why not?

ASSESSMENT 3

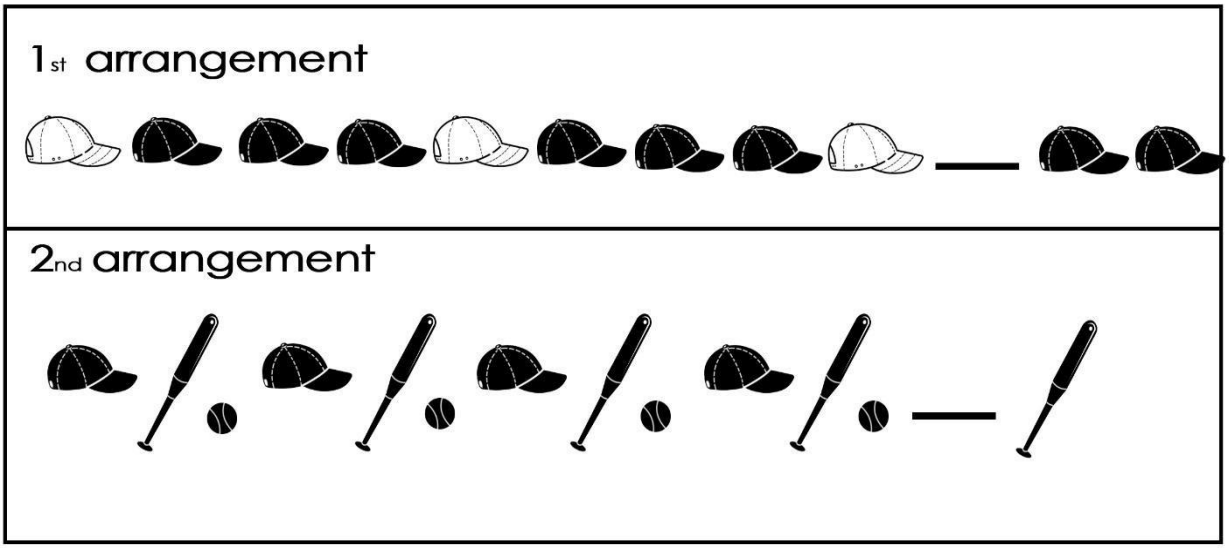

Study the two arrangements below. Each of them has a missing term.

Sam says that this 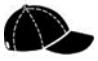 is the missing term in the 1st arrangement.

Sarah says that this 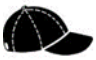 is the missing term in the 2nd arrangement.

Who between Sam and Sarah is correct? Explain your answer.

ASSESSMENT 4

Look at the given number, letter, and shape.

6 **C** 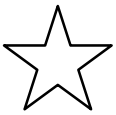

Create a repeating pattern using any two or more of the given number, letter, and shape.

Draw your pattern below.